Y4 **Name** .....

Sheet 48 PLOTTING CO-ORDINATES 48

Plot the points and join them up in the order given to form a quadrilateral. Identify the shape.

1

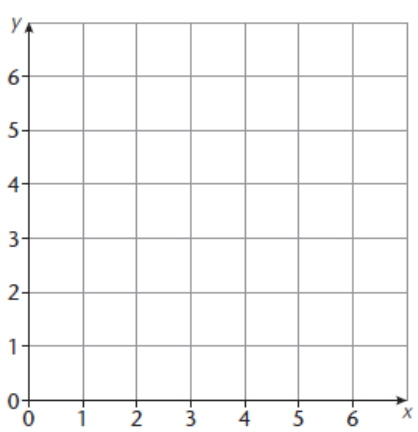

(2, 1) (4, 5) (6, 4) (4, 0) (2, 1)

The shape is a

2

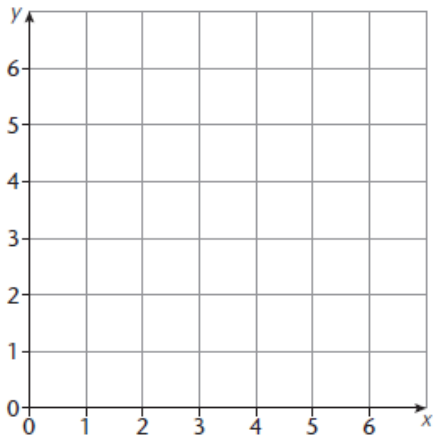

(1, 2) (0, 6) (4, 5) (5, 1) (1, 2)

The shape is a

.....

3

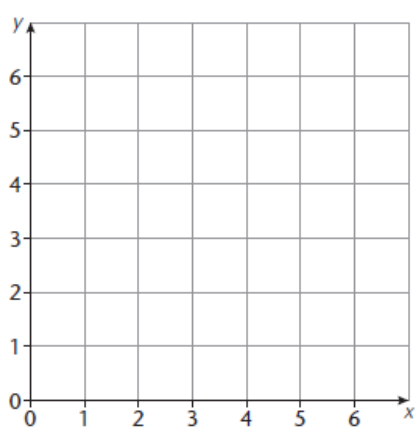

(0, 1) (2, 3) (6, 2) (4, 0) (0, 1)

The shape is a

4

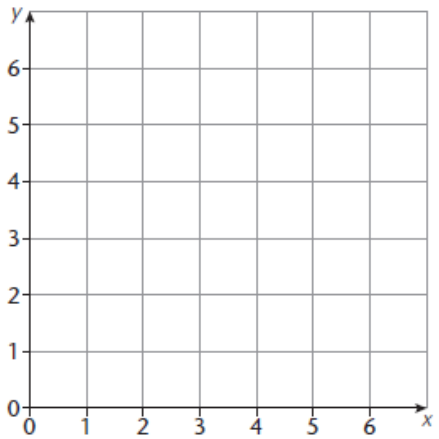

(1, 3) (3, 6) (6, 4) (4, 1) (1, 3)

The shape is a

.....

Answer sheet below

Answers

HS48

1 rectangle
2 rhombus
3 parallelogram
4 square