Think together

1 Which of these boards are split into quarters?

A

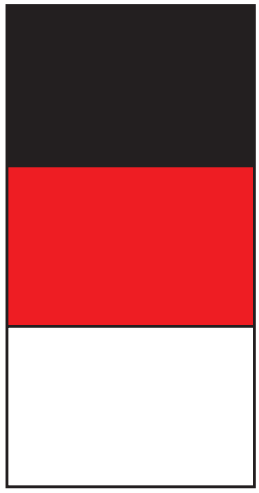

B

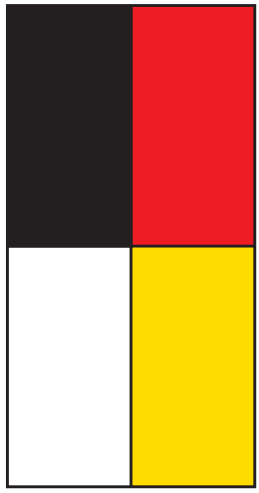

C

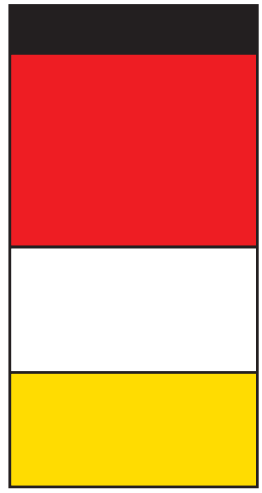

D

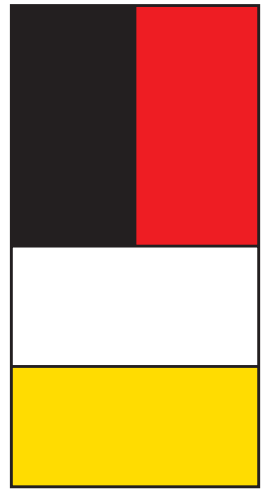

2 Which of these shapes are split into quarters?

A

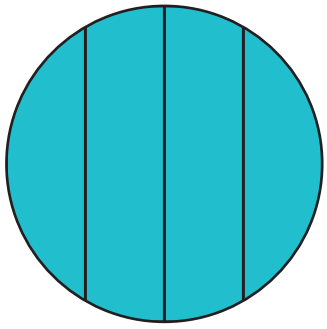

C

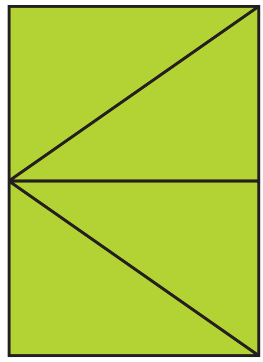

B

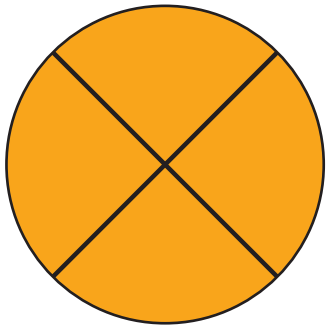

D

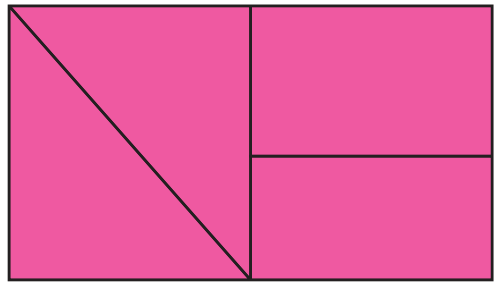

CHALLENGE

3

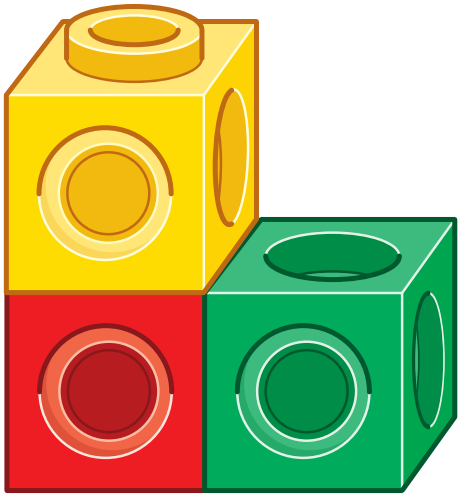

This is a quarter of a shape.

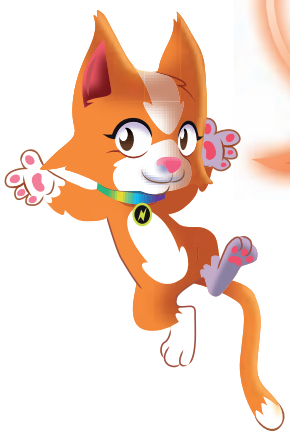

What could the whole shape be?

Four quarters make one whole.

I am going to use 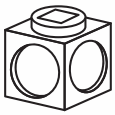 to make the shape.

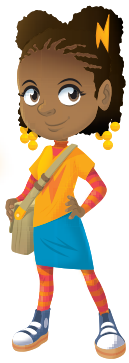

→ Practice book 1C p49