Explain which child has read the time correctly for each clock face.

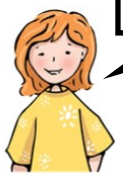

It's quarter past four.

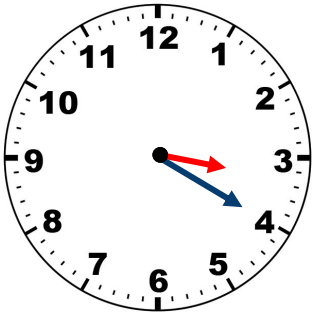

It's twenty past three.

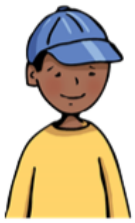

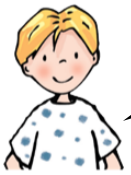

It's twenty five past nine.

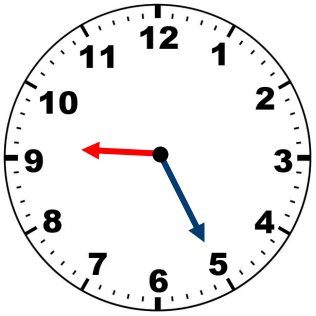

It's five past nine.

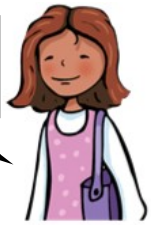

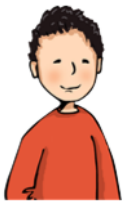

It's five past seven.

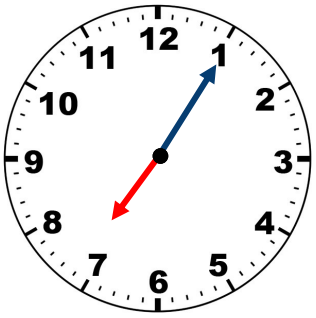

It's one past seven.

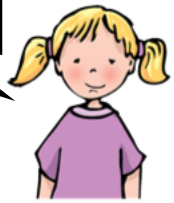

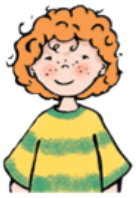

It's twenty past two.

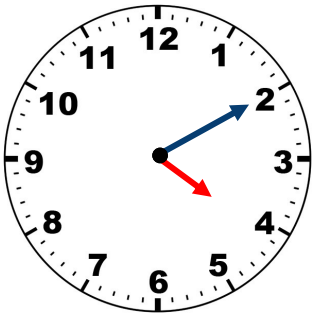

It's ten past four.

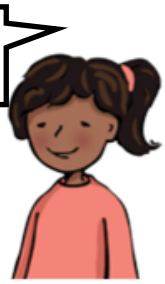